Werkblad: meer/minder/evenveel

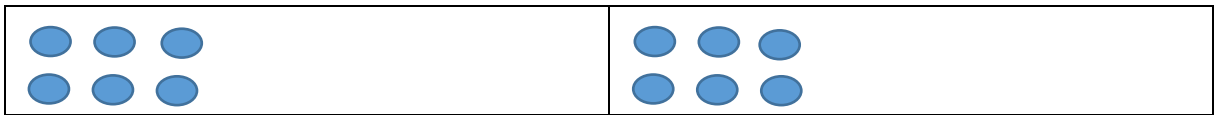

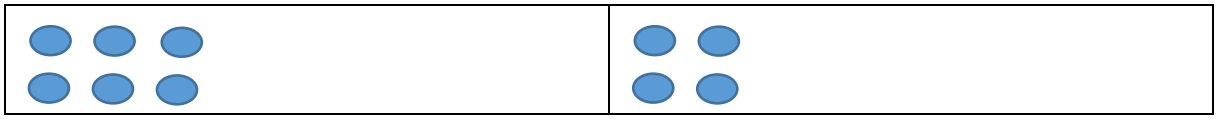

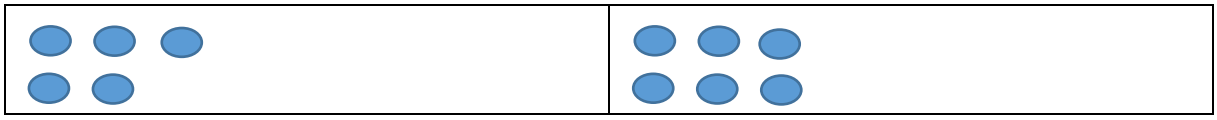

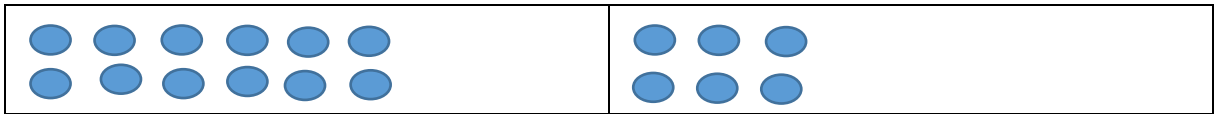

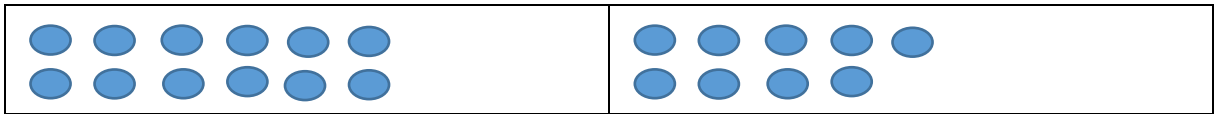

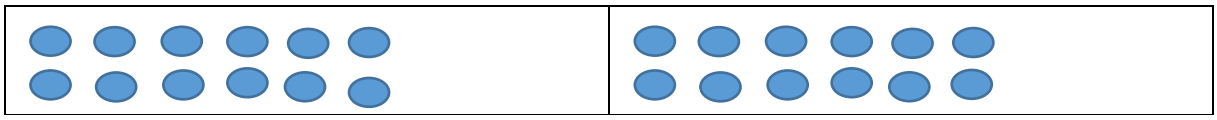

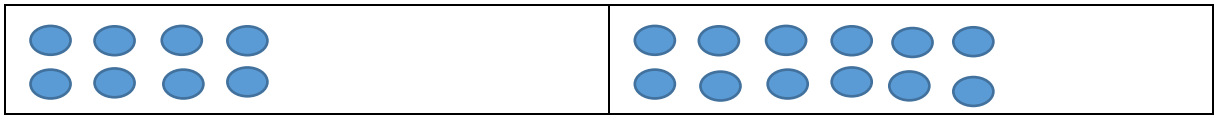

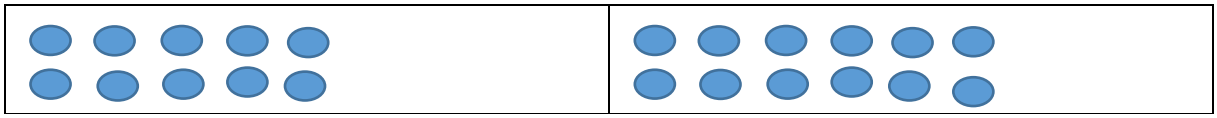

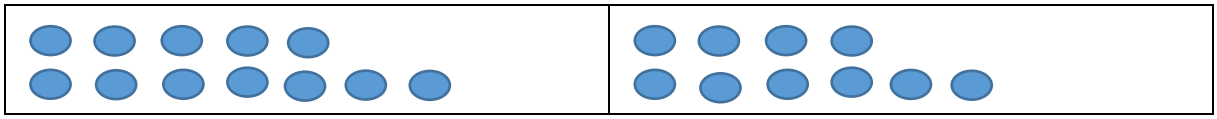

Waar staan meer rondjes? Links of rechts? Schrijf de juiste hoeveelheden ernaast.

© Rekenproject | PO-ZK | RID | UvA | Onderwijsadvies